Help Reginald add numbers

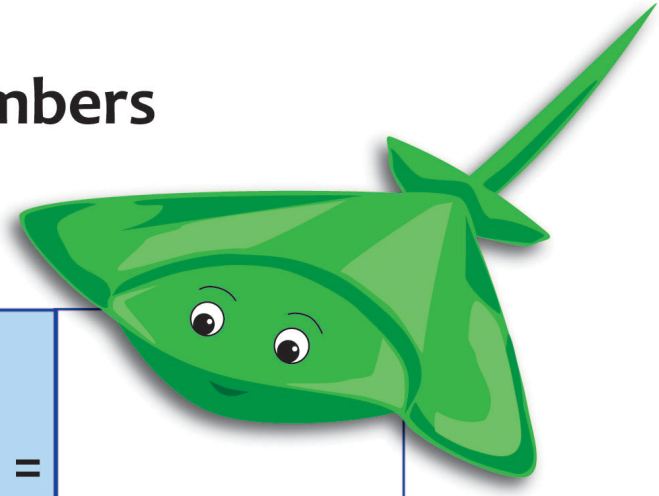

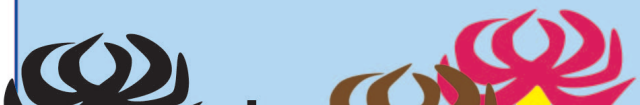

1 + 2 =

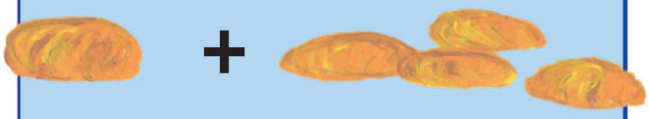

1 + 4 =

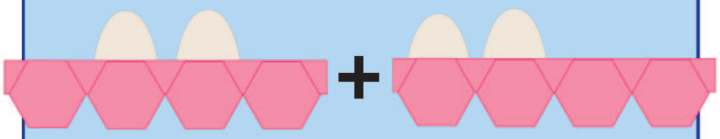

2 + 2 =

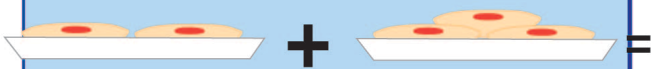

2 + 3 =

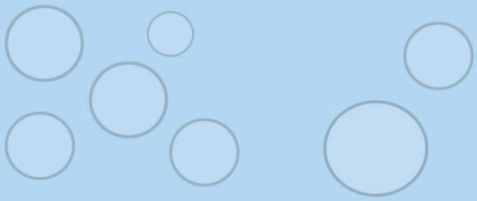

5 + 2 =

Ori the Octopus

www.annehelendonnelly.com